NAME _____ DATE _____

A Large Circle Graph

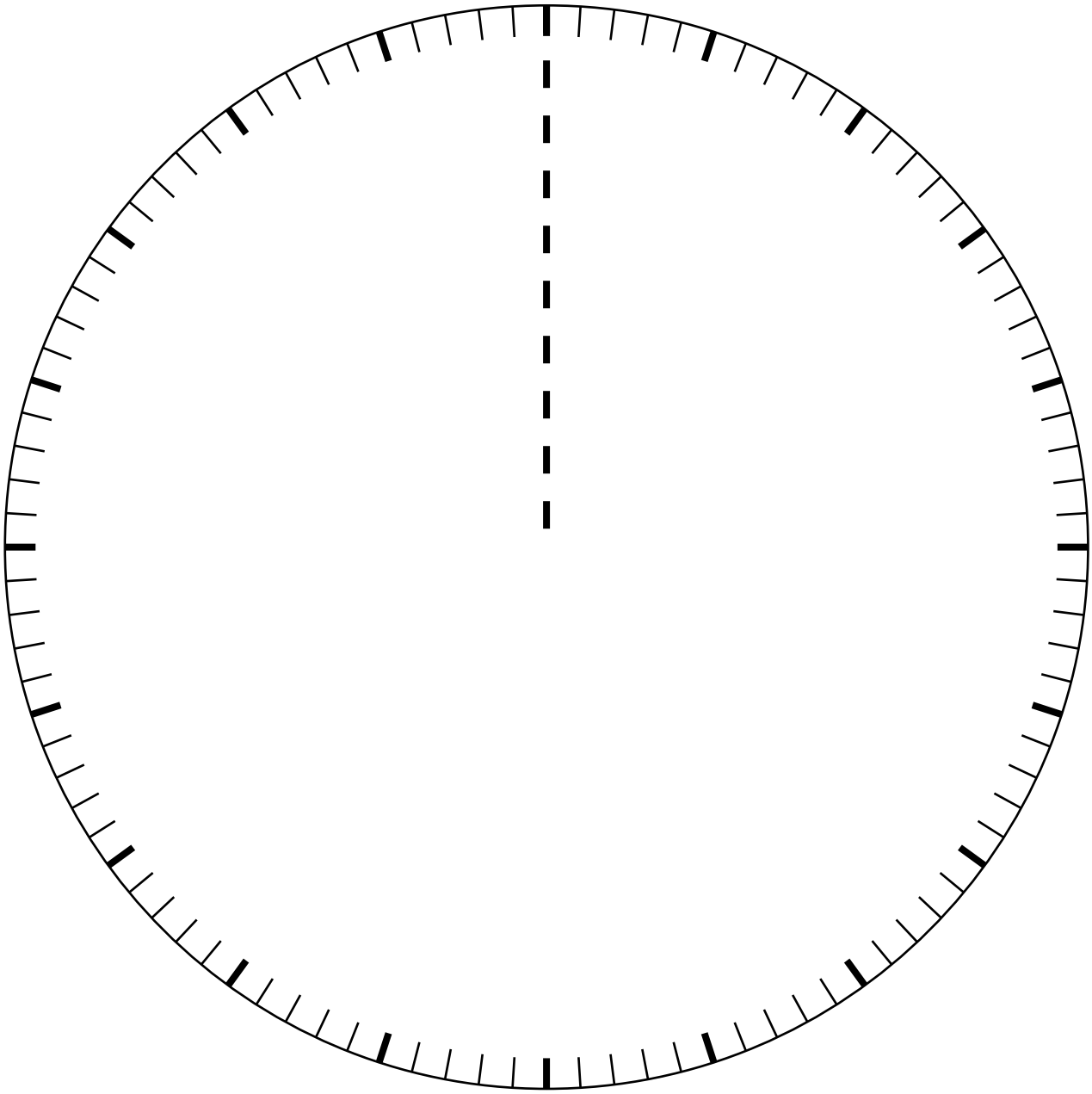

COPYRIGHT © 2010 JUMP MATH: TO BE COPIED

NAME _____ DATE _____

Small Circle Graphs

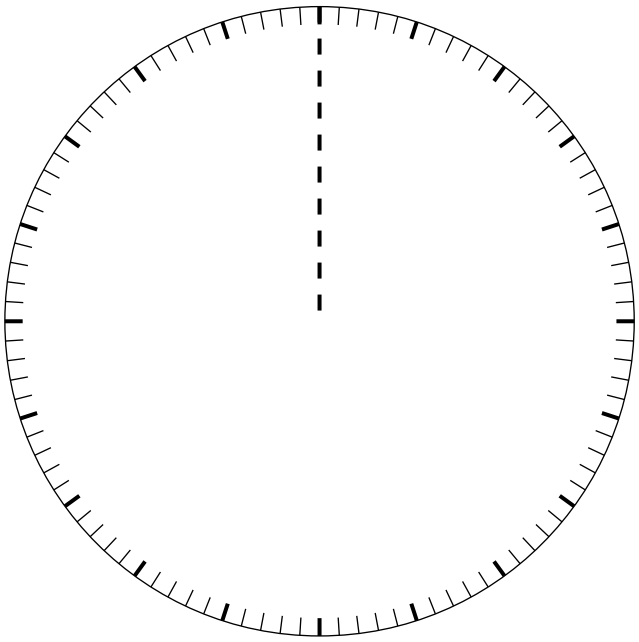

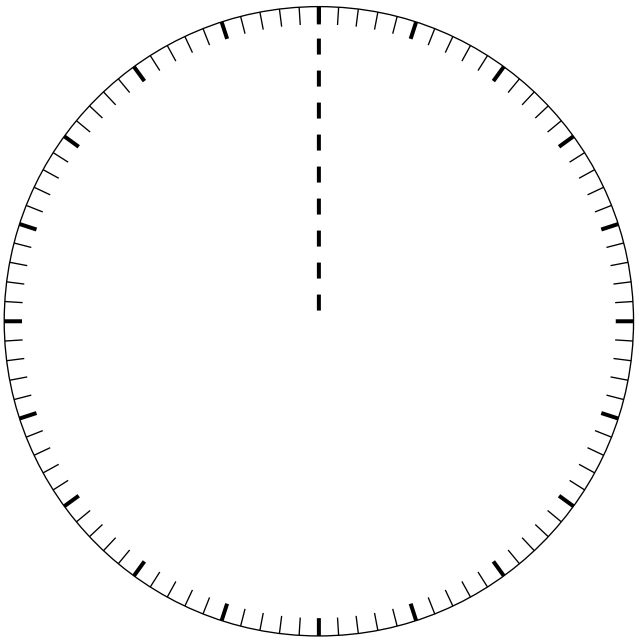

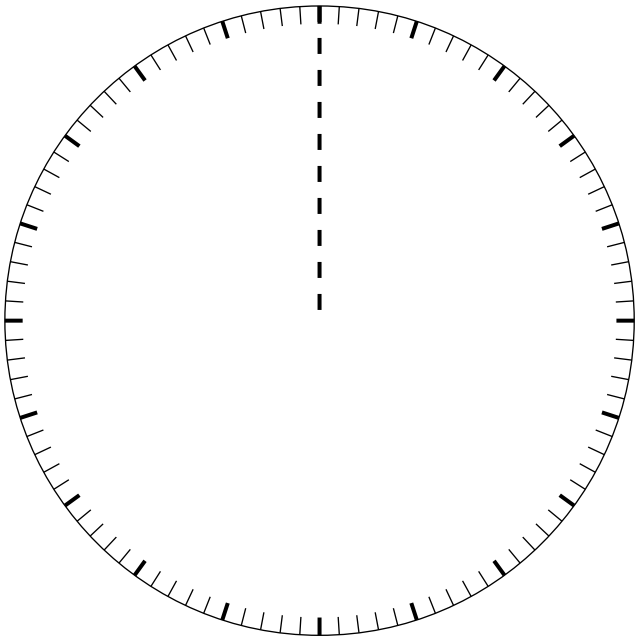

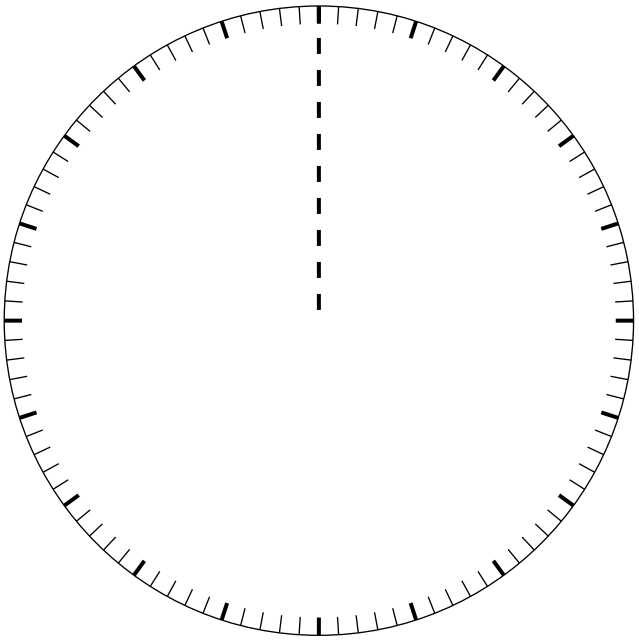

COPYRIGHT © 2010 JUMP MATH: TO BE COPIED

NAME _____ DATE _____

Matching Data to Graphs

Match the data with its graph.

1.

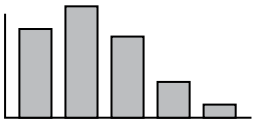

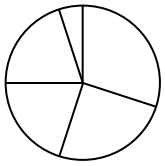

Favourite Sport	Frequency	Fraction of Total
Hockey	42	$\frac{3}{10}$
Soccer	35	$\frac{1}{4}$
Baseball	28	$\frac{1}{5}$
Volleyball	28	$\frac{1}{5}$
Other	7	$\frac{1}{20}$

2. Martha's math test scores (out of 10):

Test#	1	2	3	4	5	6	7	8	9	10
Score	3	4	6	5	6	6	7	7	8	8

Stem	Leaf
2	9
3	8
4	2 3 7
5	1 6
6	4 9
7	1 2 6 7 7 9
8	0 0 1 4 8

3.

Month	Jan	Feb	Mar	Apr	May	Jun
Company A's home sales	3	4	5	6	5	5
Company B's home sales	10	8	6	7	6	6

4.

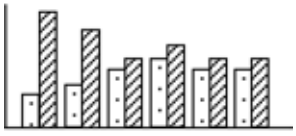

Class marks on science test:

29	84	47	69	71	72	88	64	38	42
56	51	77	79	80	80	43	81	76	77

5.

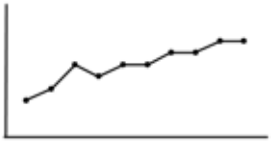

Families are surveyed about how many cars they have:

Number of cars	0	1	2	3	4
Frequency	12	15	11	5	2

COPYRIGHT © 2010 JUMP MATH: TO BE COPIED